Fractions en cercles

Complète les fractions indiquées et dessine la surface représentée, comme montré sur l'exemple.

Beispiel 1

$\frac{1}{2}$

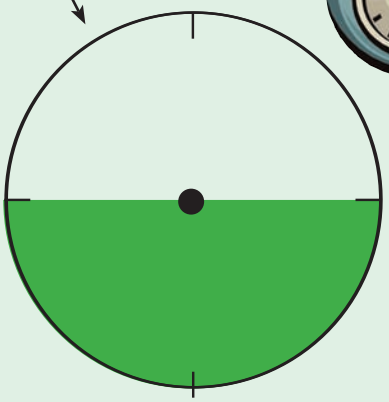

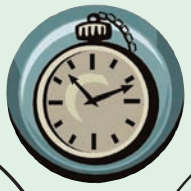

$\frac{3}{8}$

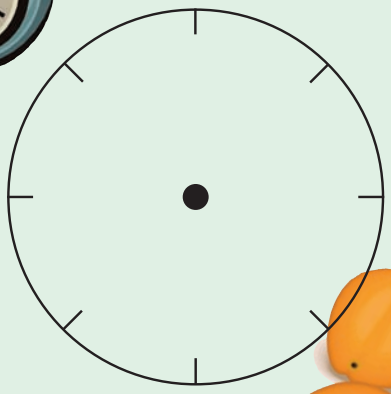

$\frac{1}{3}$

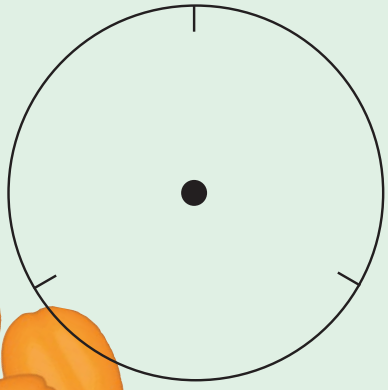

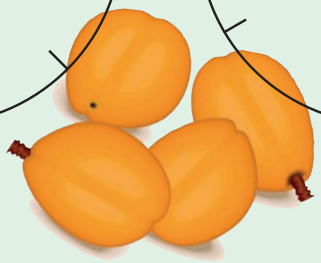

$\frac{5}{12}$

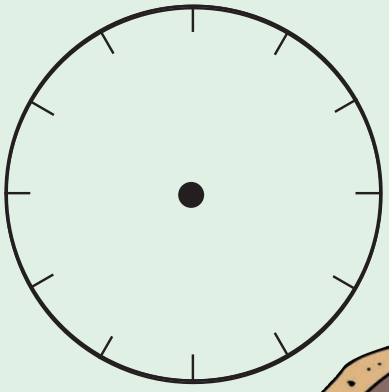

$\frac{1}{6}$

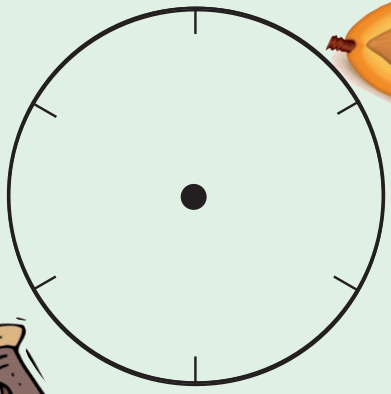

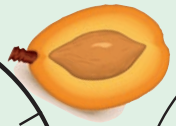

$\frac{5}{8}$

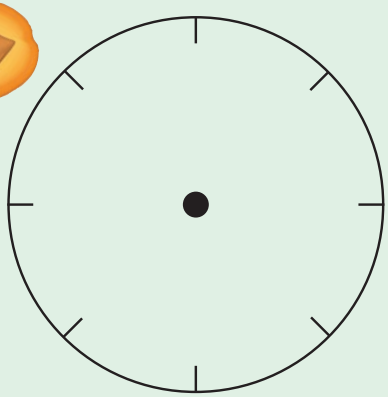

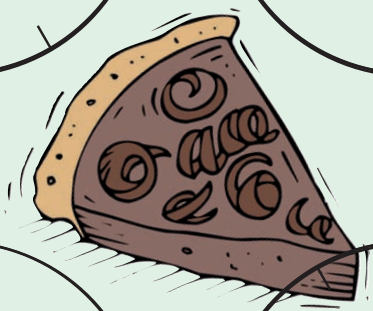

$\frac{1}{4}$

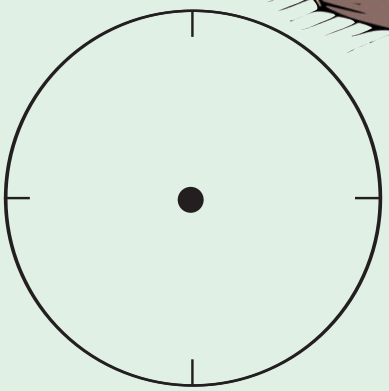

$\frac{7}{12}$

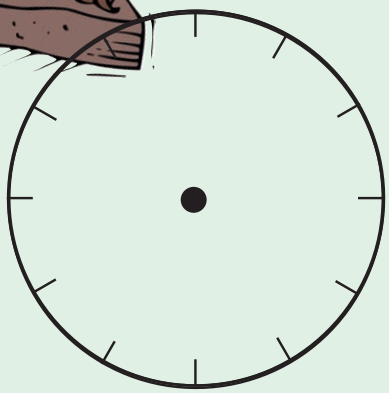

$\frac{5}{6}$

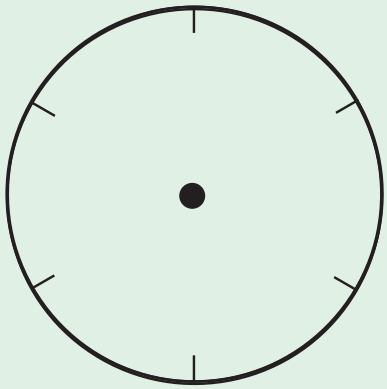

JI © Aduis

Les solutions ainsi + de 1000 feuilles pédagogiques différentes sont à télécharger gratuitement sur notre site : **www.aduis.com**. Jetez-y un coup d'œil !